Compare number sentences

1 Mo has 4 blue sweets and 3 pink sweets.

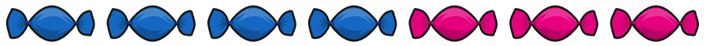

Rosie has 4 blue sweets and 5 pink sweets.

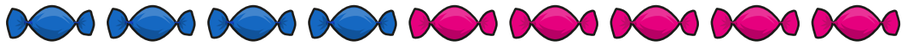

Who has more sweets? Rosie

Explain how you know.

2

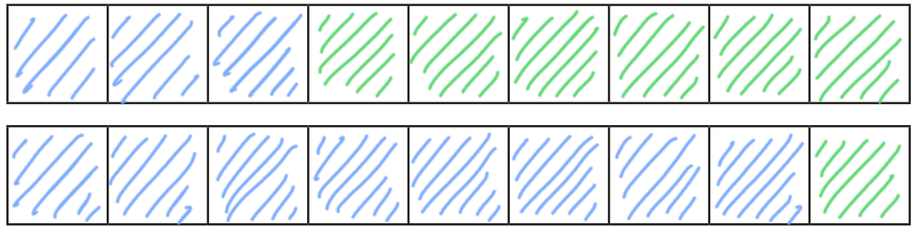

Colour the bar models to show that
3 + 6 = 8 + 1

Write one more calculation that gives the same answer.

E.g. 2 + 7

Compare answers with a partner.

3 Draw counters to show 9 + 3

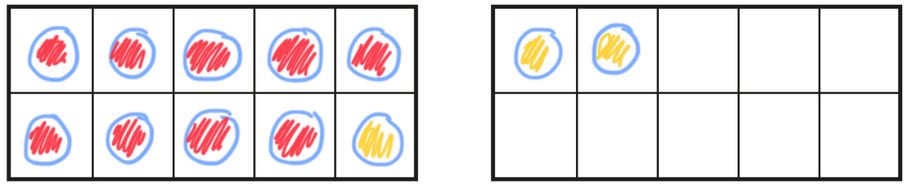

Draw counters to show 9 + 4

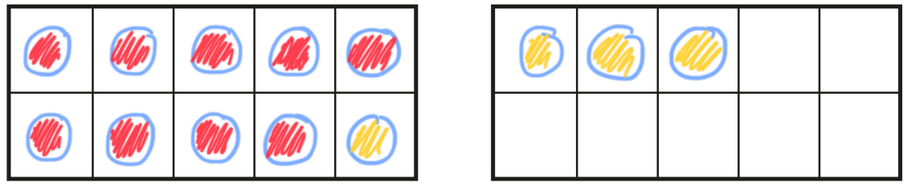

Write <, > or = to make the statement correct.

9 + 3 < 9 + 4

4 Write <, > or = to make the statements correct.

a) 3 + 5 < 3 + 9

b) 7 + 2 > 4 + 2

c) 10 + 5 = 9 + 6

© White Rose Maths 2019

5 Cross out counters to show 9 – 3

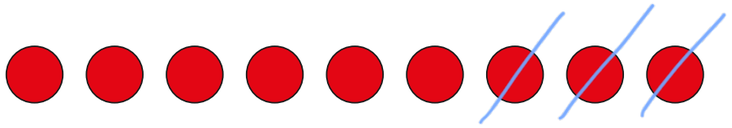

Cross out counters to show 9 – 4

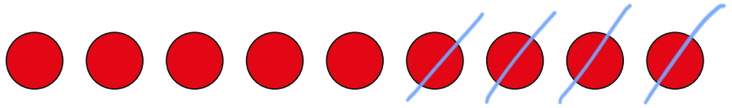

Write <, > or = to make the statement correct.

9 – 3 > 9 – 4

6 Write <, > or = to make the statements correct.

a) 20 – 5 > 20 – 6

b) 17 – 4 > 13 – 4

c) 11 – 3 = 12 – 4

7 Complete the additions.

a) 4 + 1 = 3 + 2

b) 14 + 1 = 13 + 2

c) 9 + 11 = 10 + 10

d) 10 + 9 = 11 + 8 = 12 + 7

8

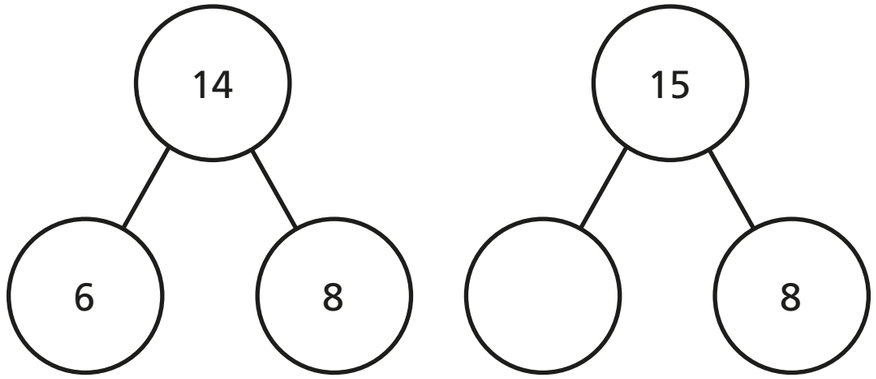

Teddy knows what the missing number is without calculating.

Explain how Teddy knows this.

What is the missing number? 7

© White Rose Maths 2019