Compare objects

1 Write the missing phrase.

greater than | less than | equal to

a) 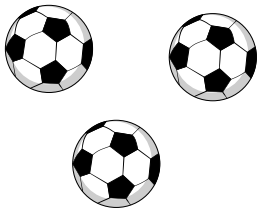 is _____ 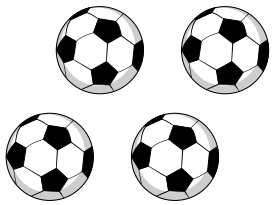

b) 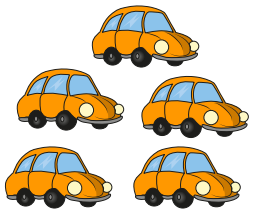 is _____ 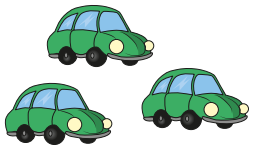

c) 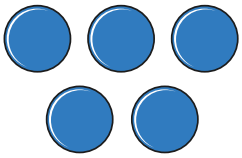 is _____ 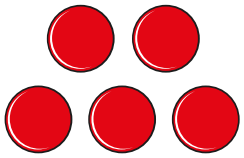

d) 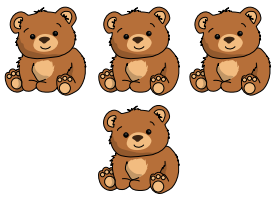 is _____ 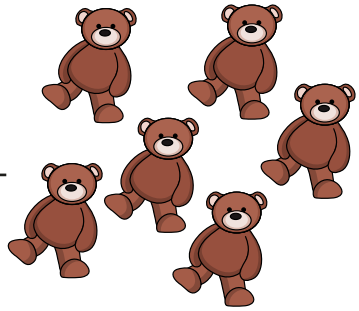

e) 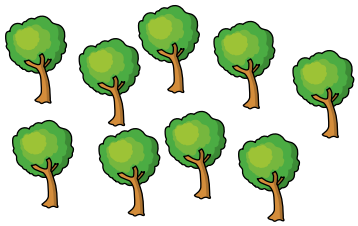 is _____ 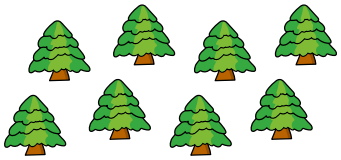

2

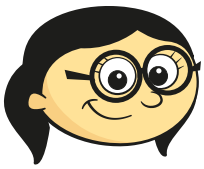

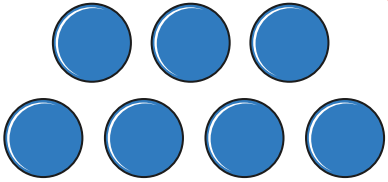

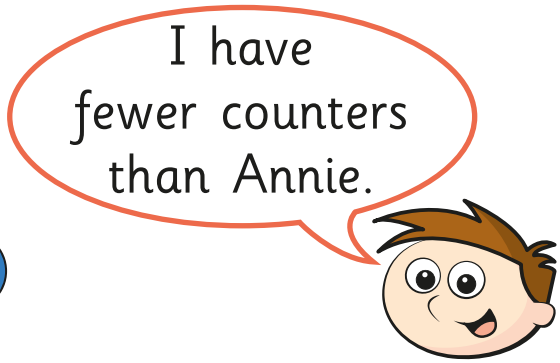

Draw Teddy's counters.

Is there more than one answer?

3

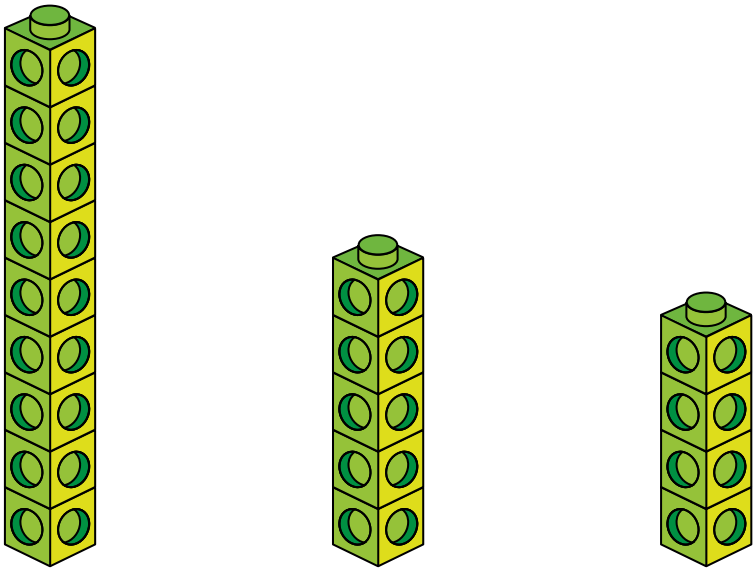

Make these towers with cubes.

Move 3 cubes to make the towers equal.

© White Rose Maths 2019